Year 2 Home Learning

for the week of 8th June 2020

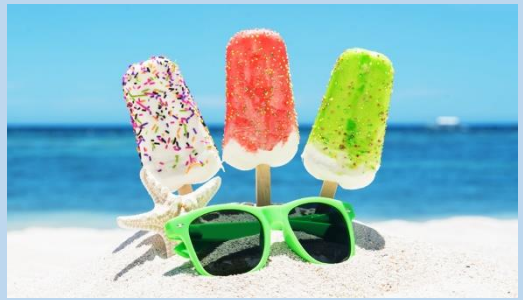

Hello again

We have chosen some Seaside themed poems for you this week – some to read - and then for you to have a go at writing your own.
The maths topic is 3D shapes. Have a hunt at home to see how many items you can find for each shape.

There are a few more documents on the Queensgate website to help with your learning. They are larger versions of the activities on these pages, but may be easier to read. You can still record all your work in your book and you don't need to print them.

Quick Links:-

Bug Club – www.activelearnprimary.co.uk
Oxford Owl – www.oxfordowl.co.uk
PhonicsPlay - https://new.phonicsplay.co.uk/
(username: march20 password: home)
Discovery Education/Espresso -
https://online.espresso.co.uk/espresso/login/Authn/UserPassword
(login = Student16519 password = student)
Rock Stars – www.ttrockstars.com
Mental Maths Games - www.topmarks.co.uk
BBC Bitesize - https://www.bbc.co.uk/bitesize/dailylessons
Top Marks - https://www.topmarks.co.uk/maths-games/

Internet safety
Please be aware that some of the video clips are on YouTube.
An adult should supervise any access to internet sites.

There are 2 seaside activities on the website.

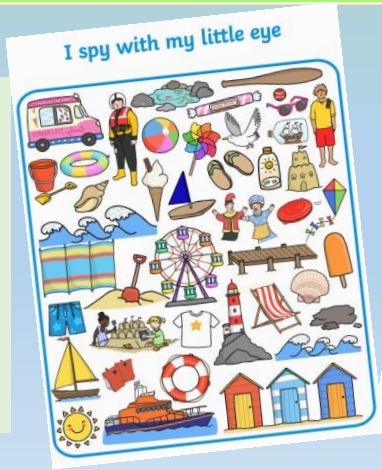

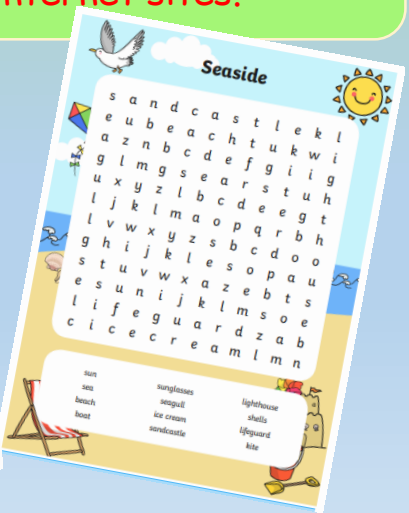

Can you correctly spell all the words on the I Spy picture?
Use a dictionary – or a grown-up, to check.

Reading Activities

Read **The Sound Keeper** poem.
(The poem & the questions are also on the school website).

- Answer the questions in your book.

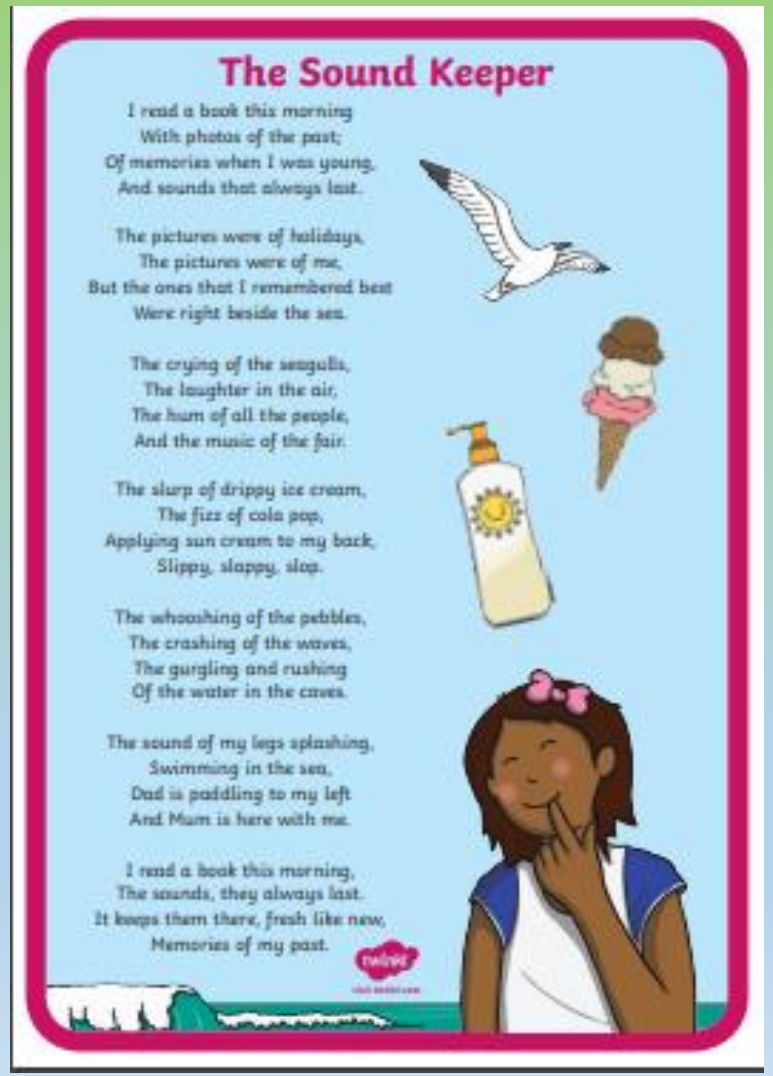

The Sound Keeper

I read a book this morning
With photos of the past;
Of memories when I was young,
And sounds that always last.

The pictures were of holidays,
The pictures were of me,
But the ones that I remembered best
Were right beside the sea.

The crying of the seagulls,
The laughter in the air,
The hum of all the people,
And the music of the fair.

The slurp of drippy ice cream,
The fizz of cola pop,
Applying sun cream to my back,
Slippy, slappy, slop.

The whooshing of the pebbles,
The crashing of the waves,
The gurgling and rushing
Of the water in the caves.

The sound of my legs splashing,
Swimming in the sea,
Dad is paddling to my left
And Mum is here with me.

I read a book this morning,
The sounds, they always last.
It keeps them there, fresh like new,
Memories of my past.

The Sound Keeper Questions

1. When did the person in the poem read the book? Tick one.
   - ◯ in the morning
   - ◯ last night
   - ◯ Saturday
2. But the ones that I heard best
   Were right beside the _____
   What comes next? Tick one.
   - ◯ school
   - ◯ house
   - ◯ sea
3. What was drippy? Tick one.
   - ◯ sweets
   - ◯ ice cream
   - ◯ seagulls
4. Where was Mum? Tick one.
   - ◯ on the Moon
   - ◯ reading a book
   - ◯ here with me
5. What does the book do to the sounds? Tick one
   - ◯ keeps them there
   - ◯ takes them away
   - ◯ makes them go quiet

Remember to use **BugClub** for reading and comprehension.

The Sound Keeper Questions

1. What were the pictures of? Tick two.
   ◯ holidays ◯ seagulls ◯ me ◯ Grandpa
2. The crying of the seagulls
   What other word could the poet have used instead of crying to show how the seagulls sounded?
   _____
3. What two sounds did the ice cream and cola pop make?
   _____
4. What happened when the water hit the rocks?
   _____
5. Number the events below to show the order in which they happen in the poem. The first one has been done for you.
   - [ ] pebbles whoosh
   - [ ] Dad paddles
   - [1] seagulls cry
   - [ ] sun cream slops
   - [ ] legs splash
6. I read a book this morning
   The sounds, they always last
   It keeps them there, fresh like new
   Memories of my past.
   What type of book is it and how do you think it can keep the sounds fresh like new?
   _____
   _____
   _____

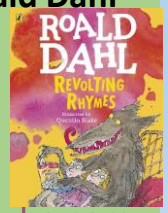

Did you know Roald Dahl wrote poetry?
Find his Revolting Rhymes here @ https://www.youtube.com/watch?v=q738kKFuhgM

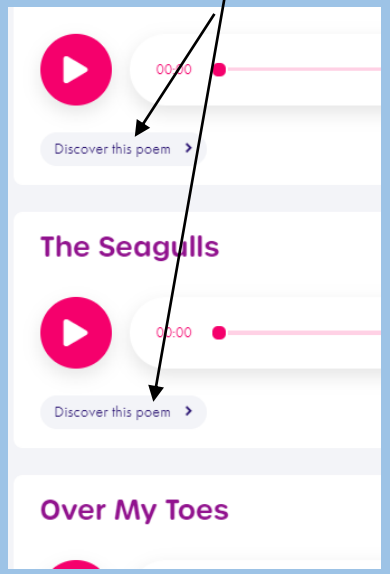

Listen to some – 'Under the sea' poems @ https://childrens.poetryarchive.org/collections/under-the-sea/

Choose the poem you would like to listen to and then click on – 'Discover this poem' to find the words.

You can listen to lots of poems about different themes – and find out about different poets @ https://childrens.poetryarchive.org/

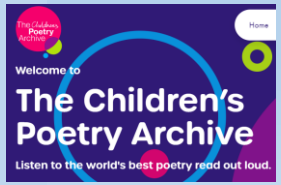

Singular = one of a thing
Plural = more than one

Singular	Plural
owl	owls
torch	torches

Follow the rules and change the singular to the plural.
Use your best handwriting!

RULE 1
For most words you just need to add s
e.g. boy = boys

Just add -s

Singular	Plural
shoe =	
pencil=	
table=	

RULE 2
If words end in s, sh, ch or x then add es
e.g. box = boxes

Just add -es

Singular	Plural
witch=	
fox=	
wish=	
glass=	

RULE 3
If words end in the consonant y then change the y to an i and add es

Change the y to an i and add -es

Singular	Plural
story=	
baby=	
army=	

RULE 4
If words end in a vowel + y then just add s
e.g. key = keys

Singular	Plural
monkey=	
donkey=	
key=	

RULE 5
If words end in f or fe then change the f to ves
e.g. half = halves

Singular	Plural
knife=	
wolf=	
shelf=	

Writing

Shape poems

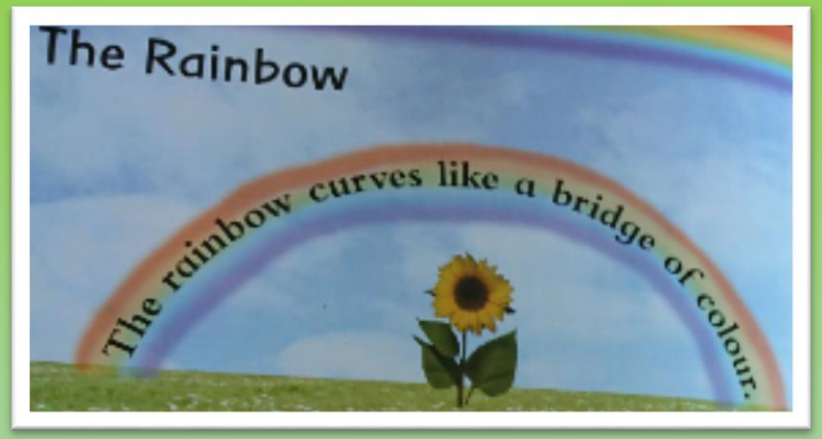

I like making shapes with my poems.

When you are writing a poem you can make patterns on the page with the words.

Step 1
Choose something from the seaside…

It could be from a rock pool -
- a shell, pebble, starfish, the waves, seaweed…

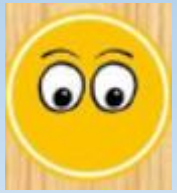

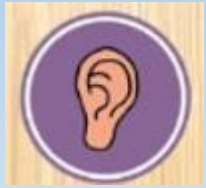

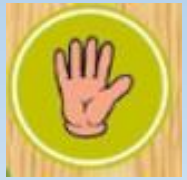

Step 2
Create a word bank of adjectives and phrases to describe your choice.

- **Use the Fantastics**

Step 3
Gather and play with words to write the lines of your poem…

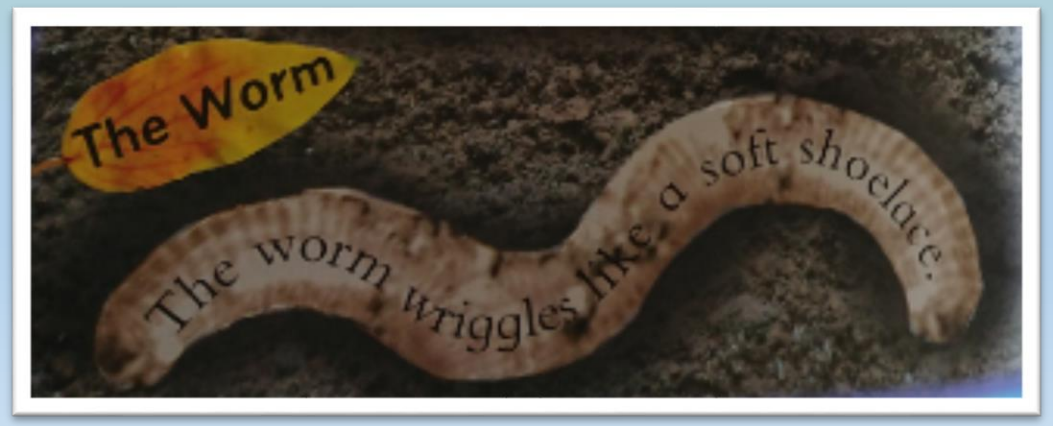

Step 4
Draw your shape and create your poem…

Writing

Shape poems

Step 1

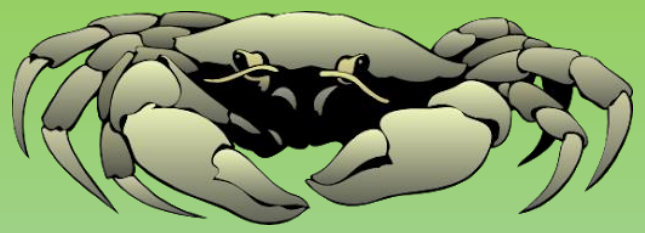

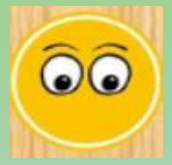

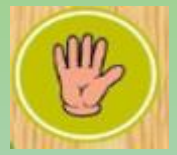

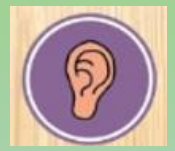

The Crab

WAGOLL

Step 2
Adjectives and phrases to describe my choice…

Glistening green

Black beady eyes glaring at me!

Scurrying like an alien ship with claws

angry

Hiding and waiting

snipping

Step 3
Gather and organise and move the words to form a poem you like…

The Crab
Glistening green
Hiding and waiting
Black beady eyes glaring at me!
Snipping Snip! Snip! Snip!
Scurrying like an alien ship with claws!
Run!!!

By Mrs Arnell

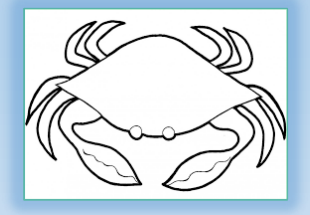

Step 4
Draw your shape and create a shape poem…

Maths - 3D Shapes

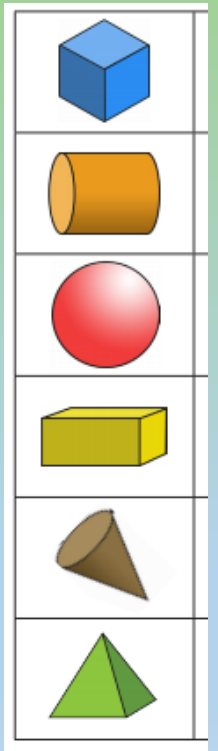

Can you match these 3D shapes to their names?

Sphere
Cuboid
Cube
Square-Based Pyramid
Cylinder
Cone

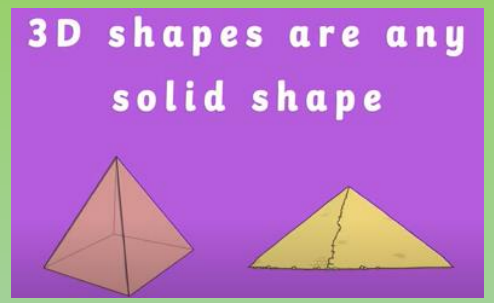

What are 3D Shapes?

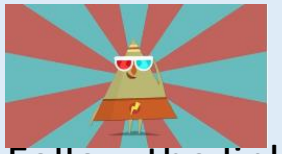

Take a look at the BBC Bitesize video clips about 3D shapes @
https://www.bbc.co.uk/bitesize/topics/zjv39j6

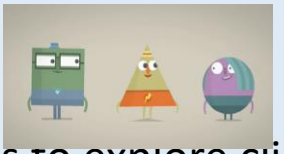

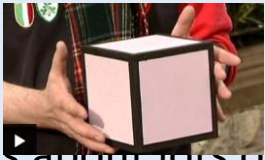

Follow the links to explore clips about lots of different shapes and where you can find them.

Find the Mini Maths and 10 Minute Maths Challenges on the Queensgate website.

Remember to use Rockstars and Hit the Button to practise your tables and mental maths.

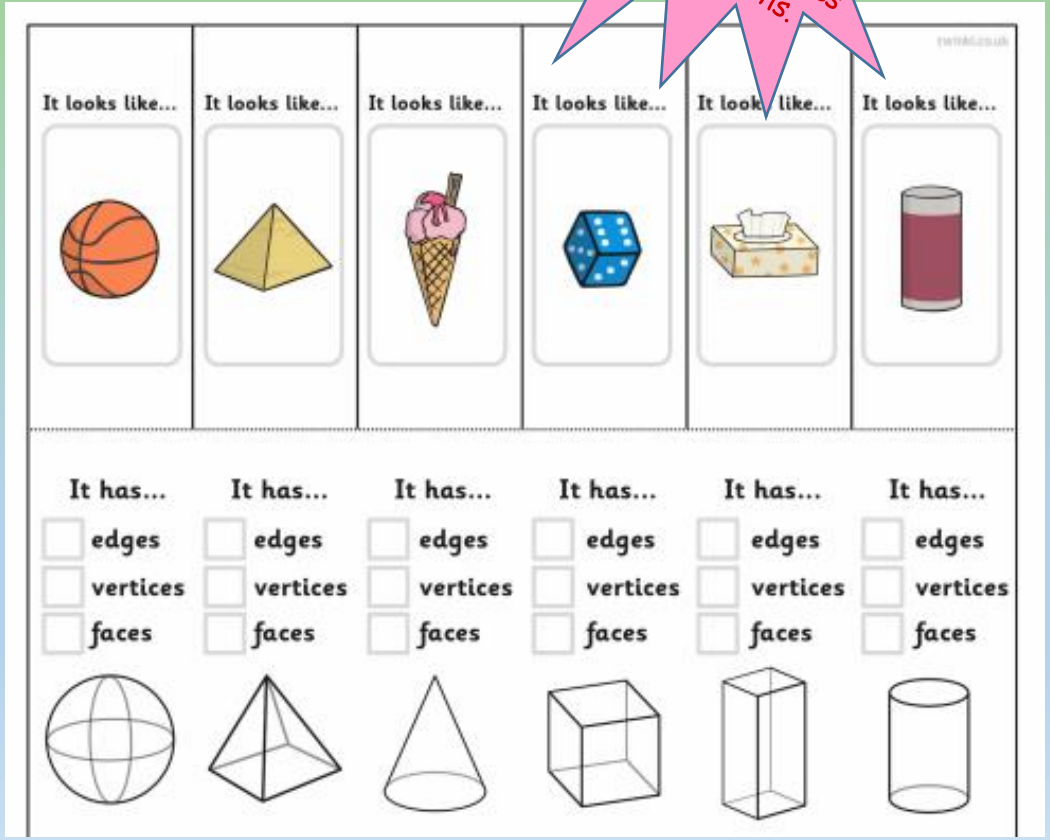

Can you describe 3D shapes by their properties?

- Number of faces
- Number of edges
- Number of vertices

Find out about the properties of 3D shapes here @
https://www.youtube.com/watch?v=3nLpD6bE4fE
and then add the information to the descriptions for each shape.
You can draw and record this in your book.

Challenge:
How many objects can you find around your home for each of the 3D shapes? Arrange them in groups and send us a photo!

Topic

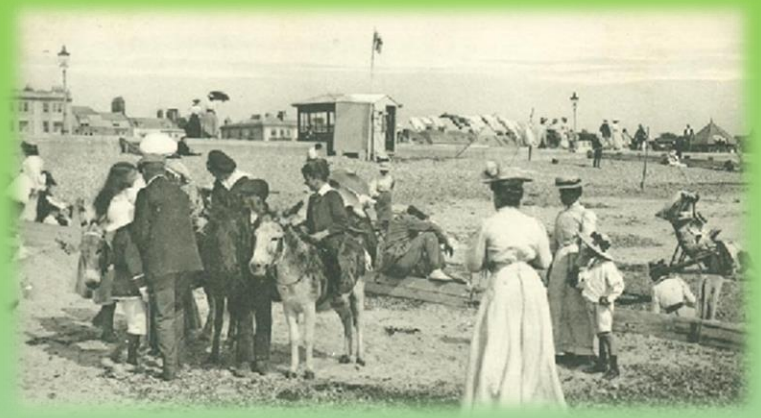

In History we are learning about Seaside Holidays from the past…

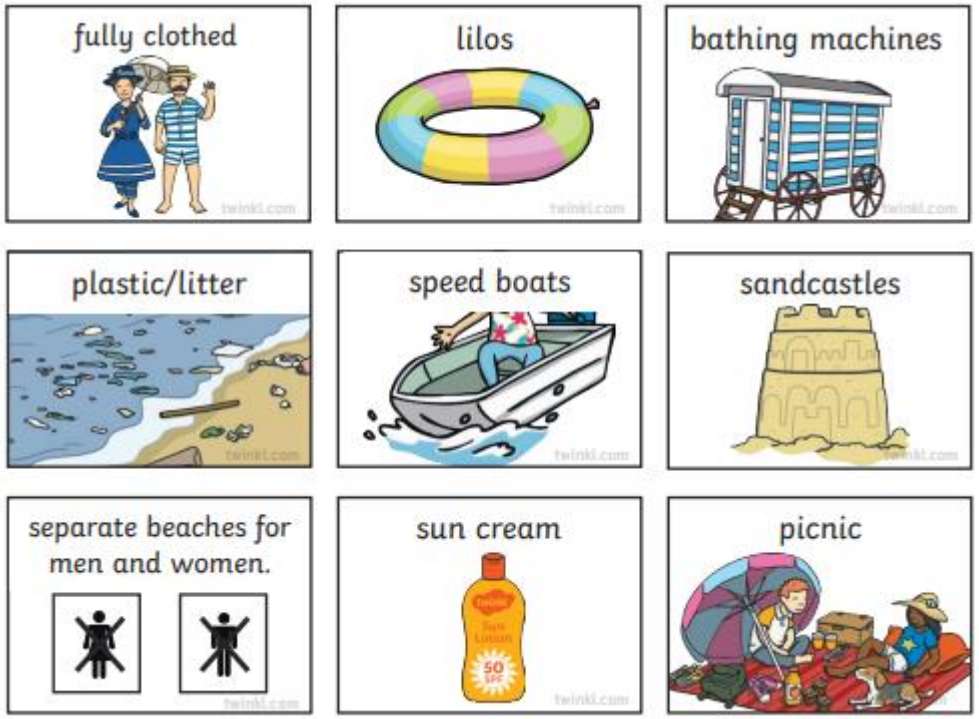

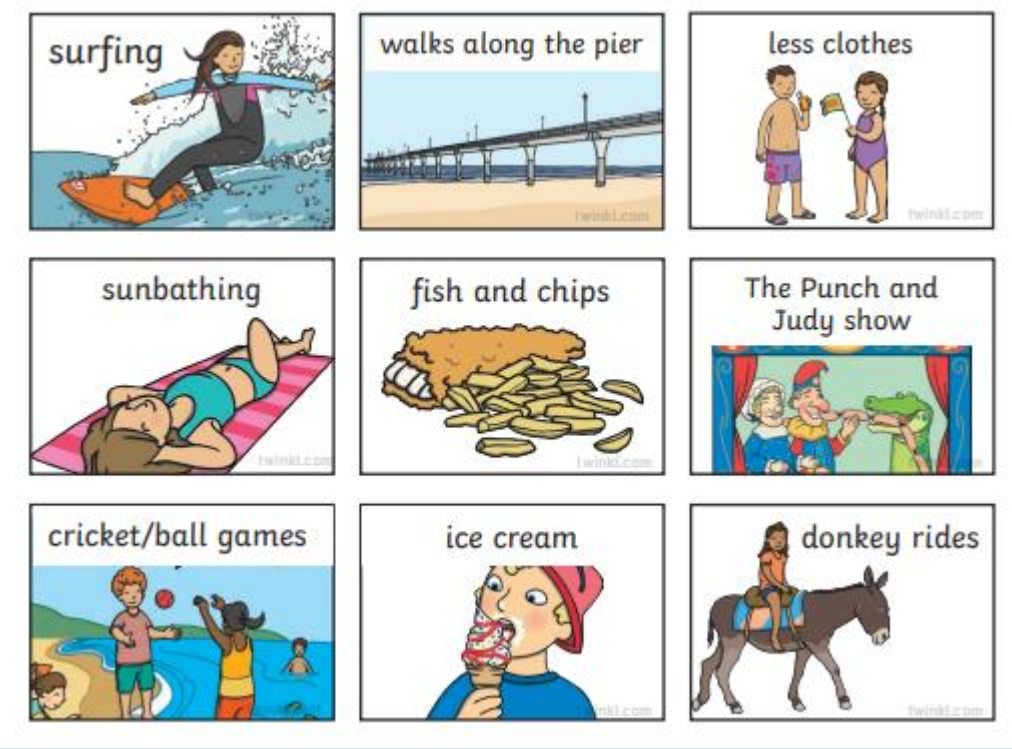

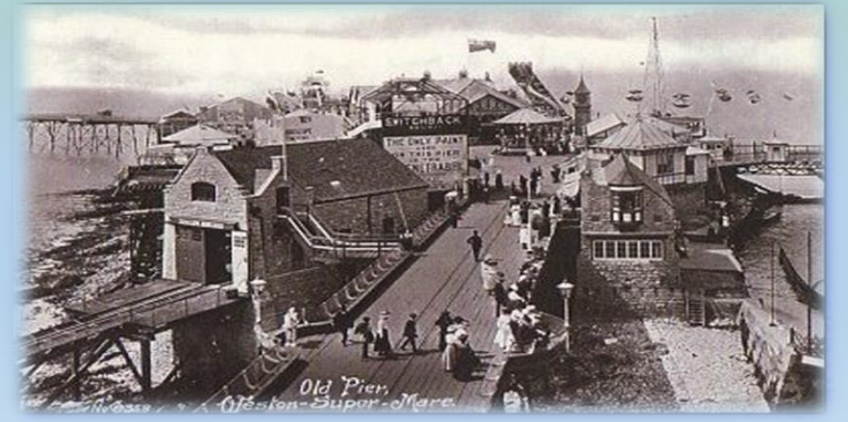

Task

Look at the pictures and sort the activities into Past and Present. The pictures are on the website.
Or you can write and do some of your own drawings.

Past	Present

Topic

How did people travel to the seaside?

How would you choose to travel? I would choose to travel by ___because ___ Imagine and describe what it was like on your transport…

Watch Magic Grandad on you tube to find out more about the sea side in Victorian times https://www.youtube.com/watch?v=RZlL77ZfXkI

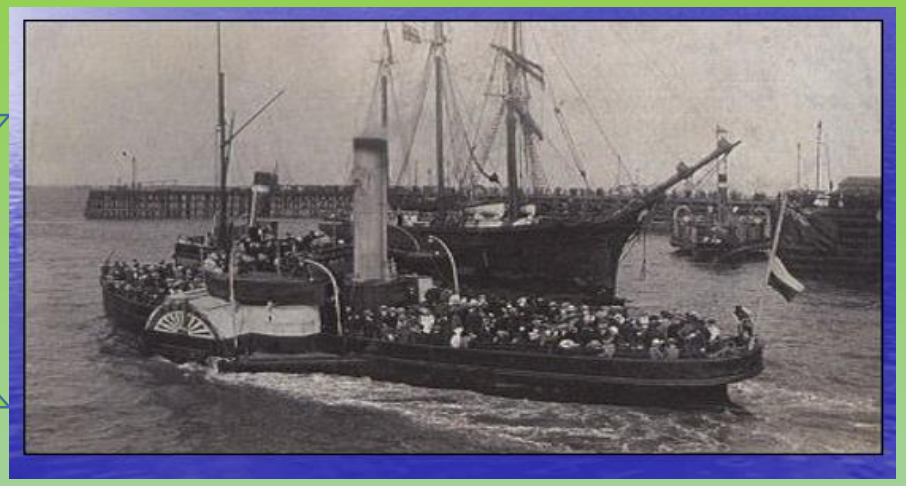

More than a hundred years ago visiting the seaside became very popular. People went for a day out.

They travelled by steam train or paddle steamer.

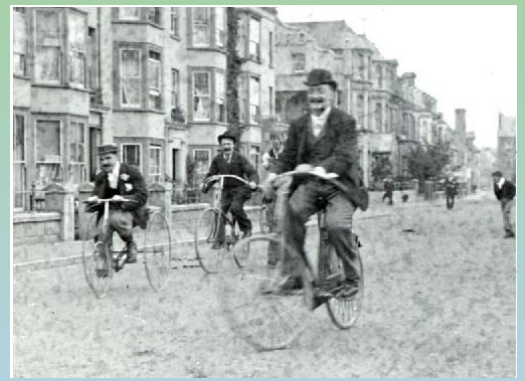

Most people travelled by train to get to the seaside

Piers were built so that people could get on and off the paddle steamer.

Steam locomotive of the London Brighton and South Coast Railway, c1906

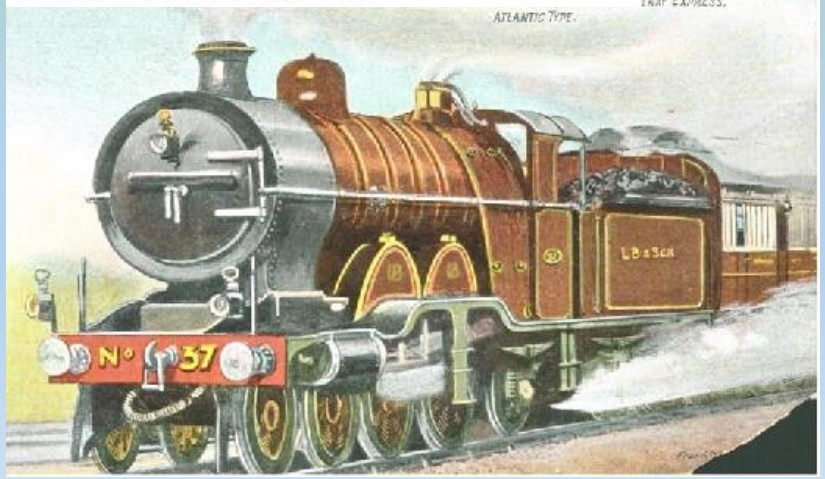

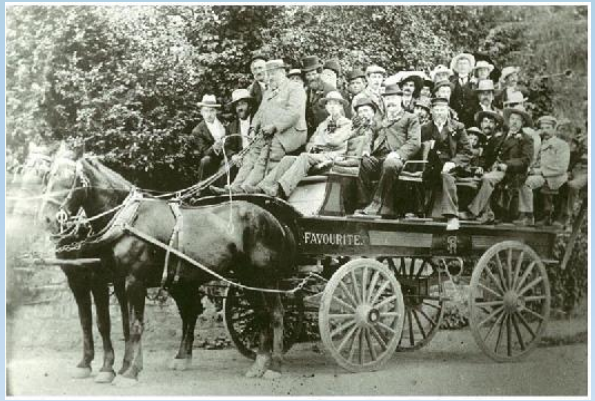

Horse drawn brakes and open topped buses- also called charabancs

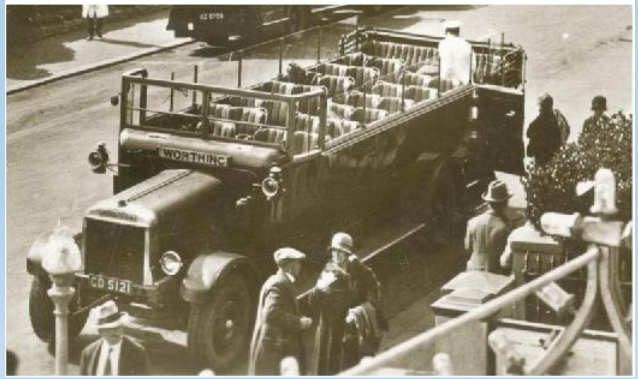

Using maps, understanding map symbols

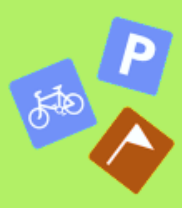

What are map symbols?

Can you find these symbols on the map below?

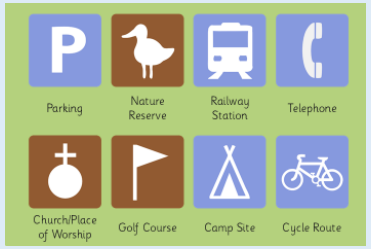

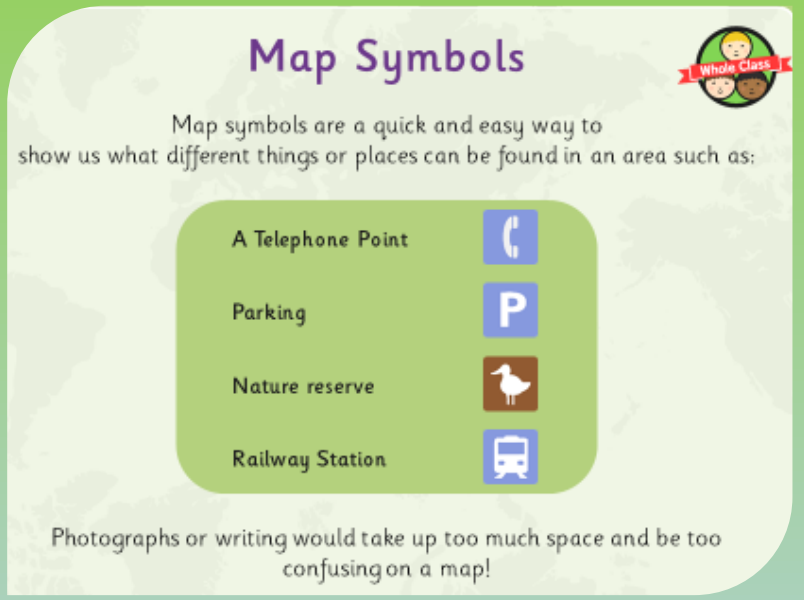

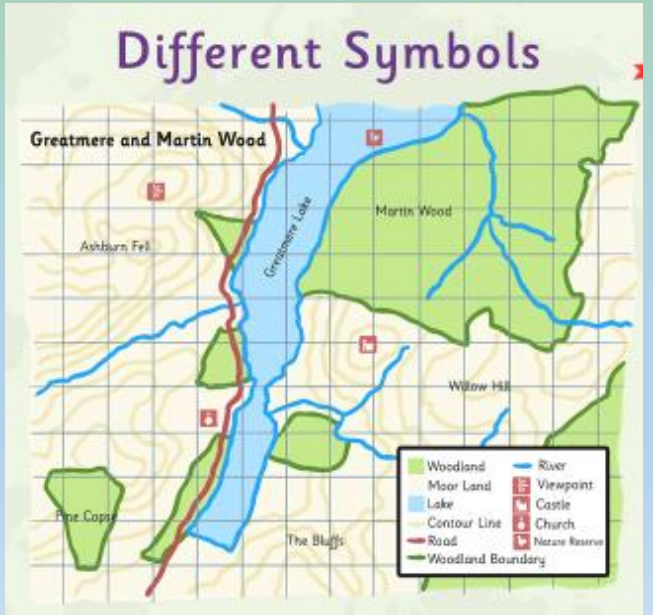

Have a look at the 'Map Symbols' powerpoint on the Queensgate website …

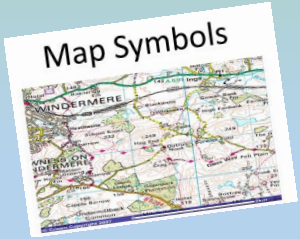

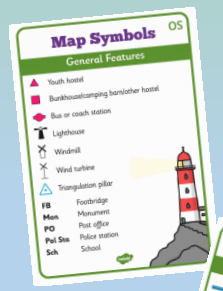

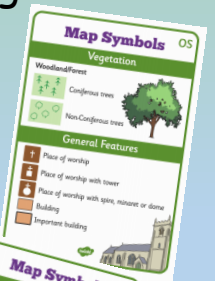

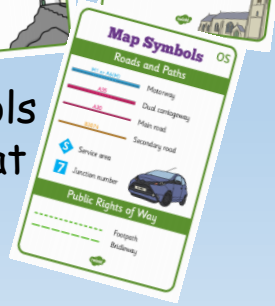

…and the 'Map Symbols Posters' to check what the symbols mean.

Map Symbol Match Up

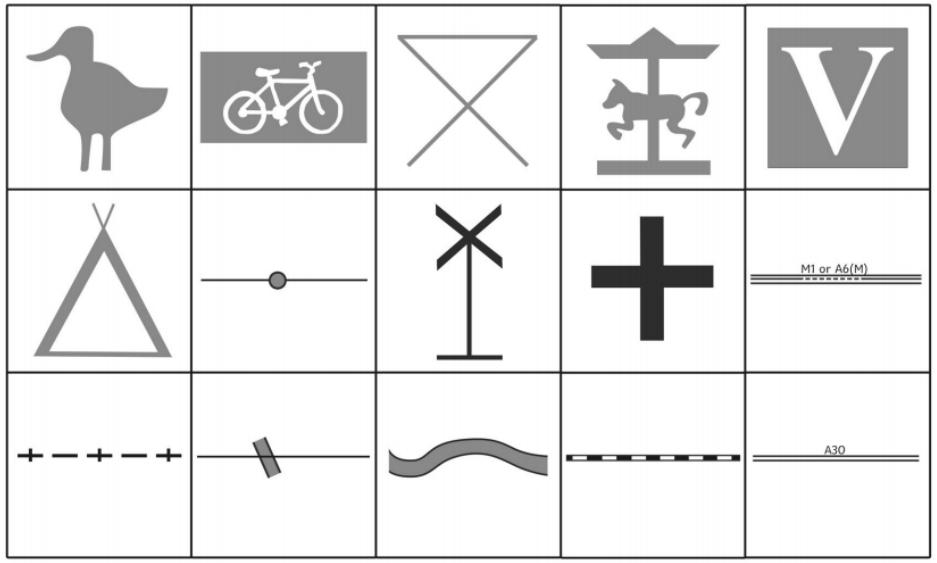

nature reserve	river	national boundary line	theme/pleasure park	visitor's centre
camp site	station	place of worship	main road	level crossing
cycle trail	motorway	wind turbine	multiple track railway line	picnic site

Can you match the symbol to the correct label? Record your answers in your book.

Spot the Map Symbols

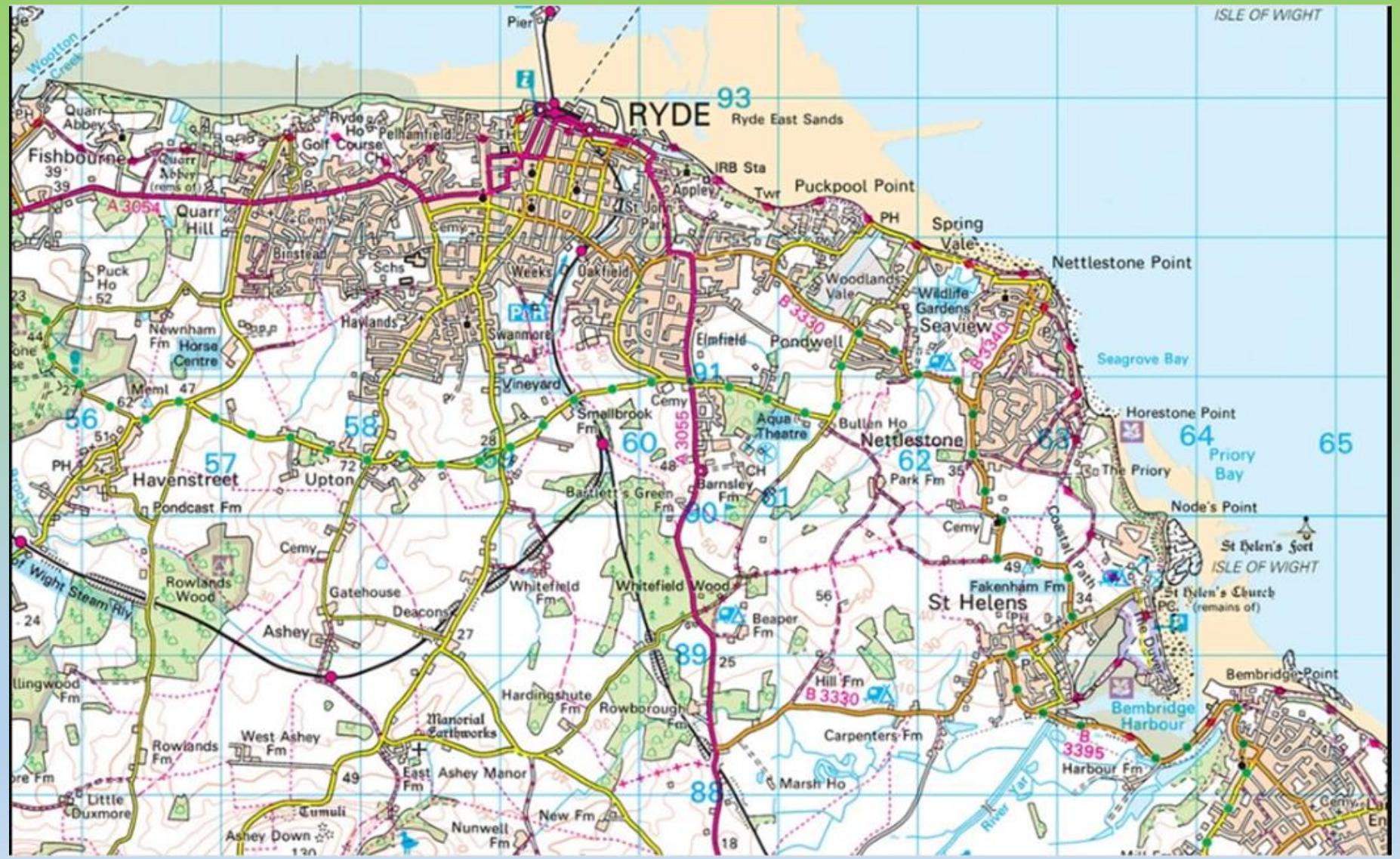

Here is a map of the Ryde area.

You can find a larger version on the Queensgate website or @…
https://cdn.shopify.com/s/files/1/0235/2253/products/6_ed1522d1-2162-415a-8a5f-d980770345d6_1024x1024.jpg?v=1485349155

How many symbols can you find in 1 minute?

How many train stations can you find?

How many churches can you find?

Are there any you don't recognise?
Ask a grown-up to help you find out what they mean?