Discovery EDUCATION | espresso

Name _____ Date _____

Telling the time - quarter past and quarter to

Write the correct time in the space below each clock.

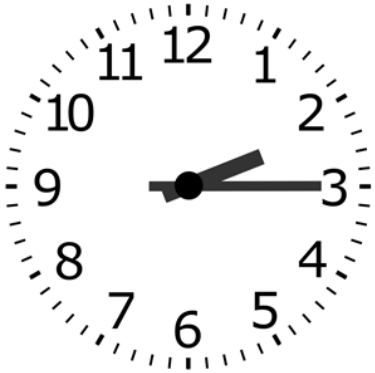

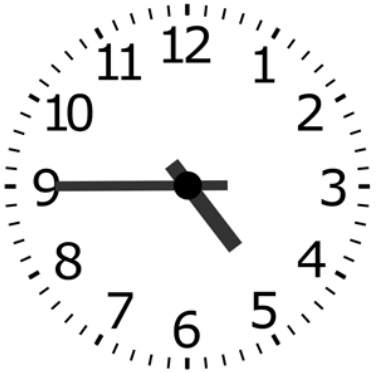

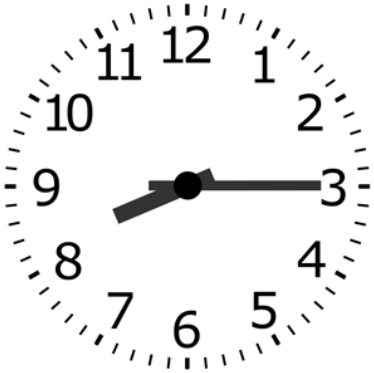

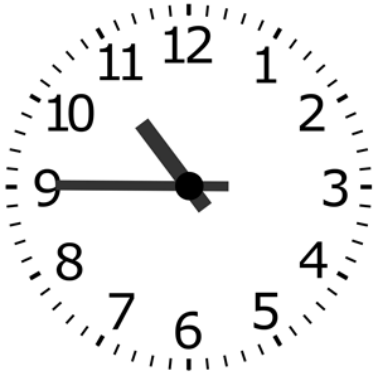

Draw the correct time on the clocks.

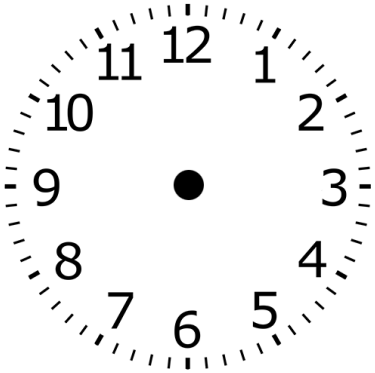

Quarter past seven

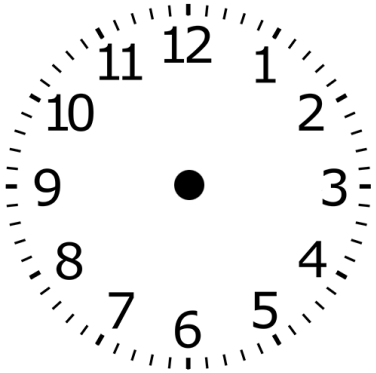

Quarter to twelve

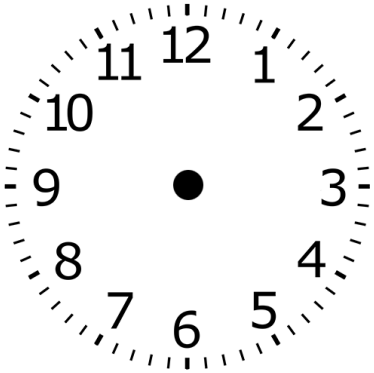

Quarter to one

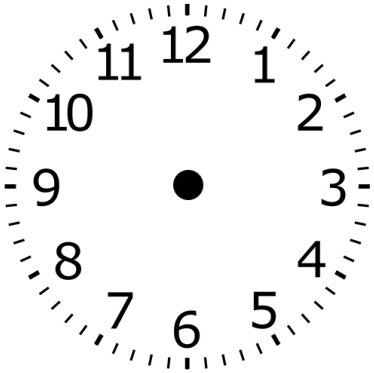

Quarter past five

© Discovery Education Europe Ltd.