Thursday 21st January 2021 https://whiterosemaths.com/homelearning/year-1/week-10-geometry-shape/

Sort 2-D shapes

1 Match the groups of shapes to the labels.

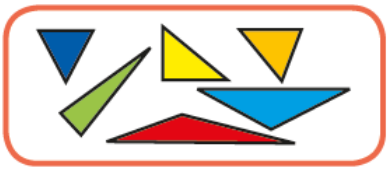

rectangles

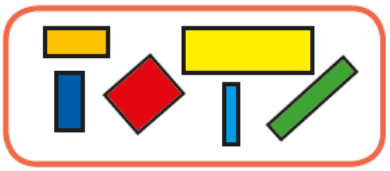

circles

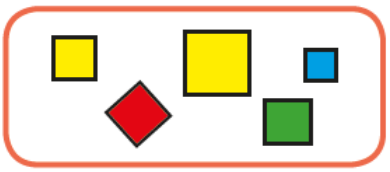

triangles

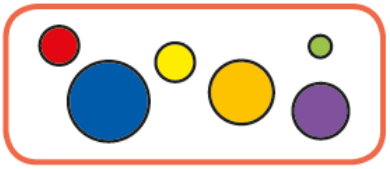

squares

2

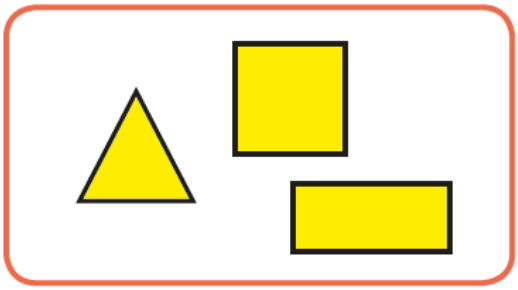

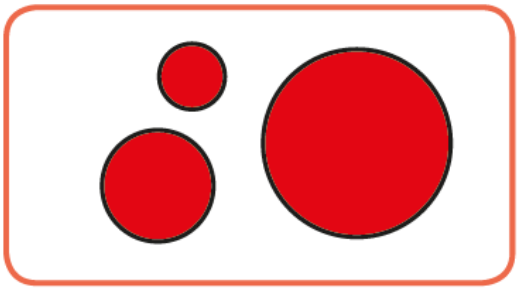

How have the shapes been sorted?

3

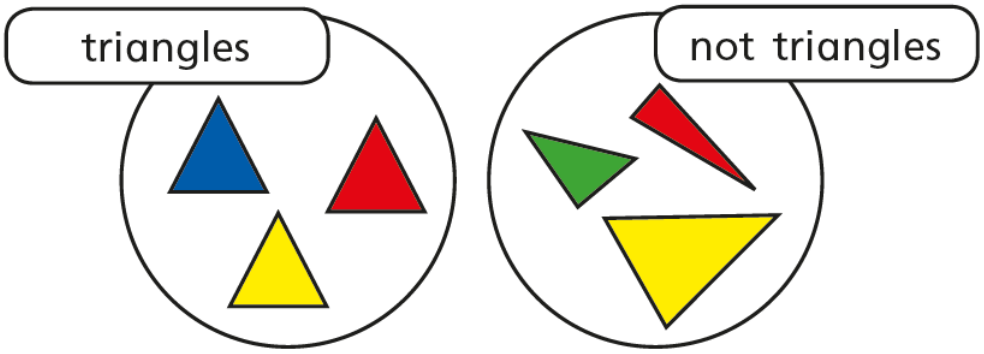

Eva has sorted some shapes.

a) Is Eva correct?

b) Draw a shape that is not a triangle.

4 Sort the shapes into groups.

The first one has been done for you.

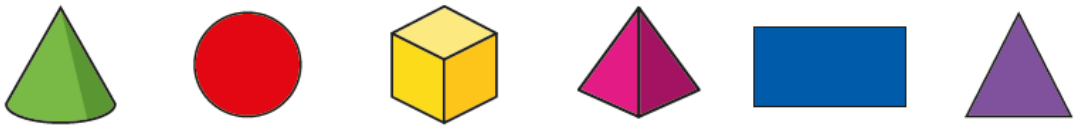

A B C D E F

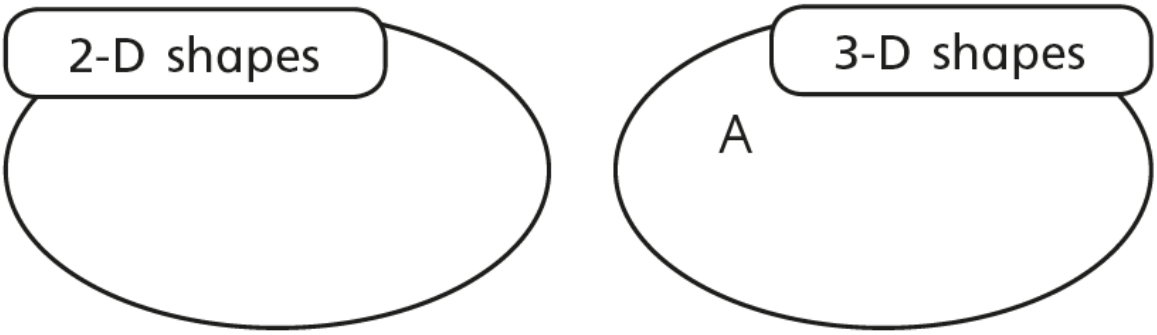