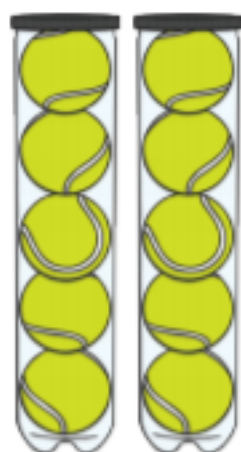


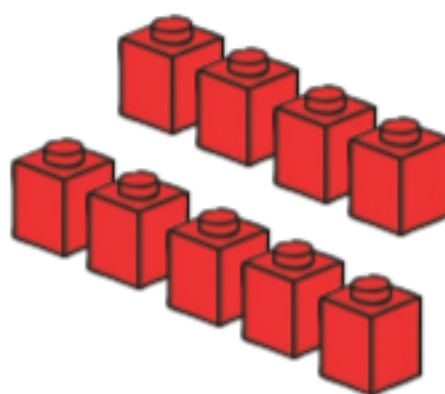
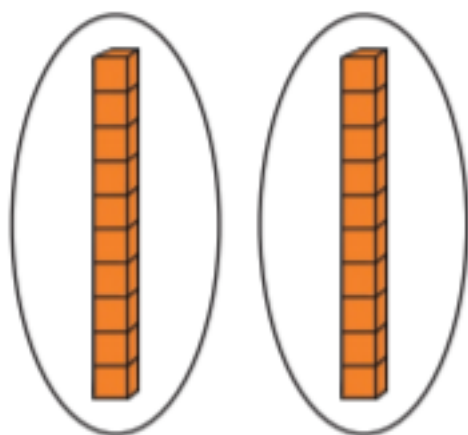

Make Equal Groups – Grouping



Which of these pictures match the calculation?



$$10 \div 5$$




Can you think of other ways to represent this calculation either with equipment or by drawing?




Derek the Divider has done these divisions.

$$22 \div 2$$




?

$$30 \div ?$$



6

$$? \div ?$$



4