Tuesday 2nd March 2021

Add by making 10

1 The ten frames show that 6 + 7 is the same as 10 + 3

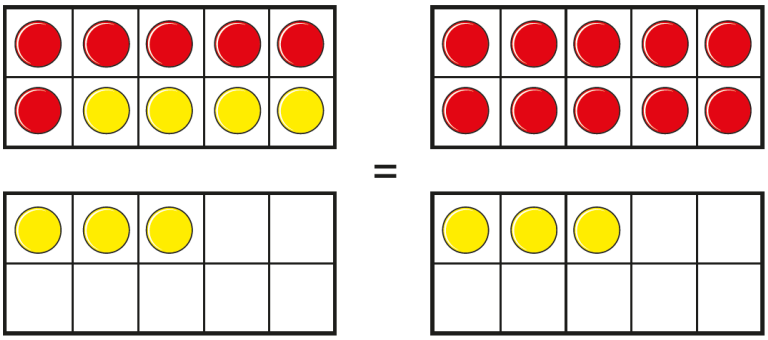

Draw counters to show that 5 + 6 is the same as 10 + 1

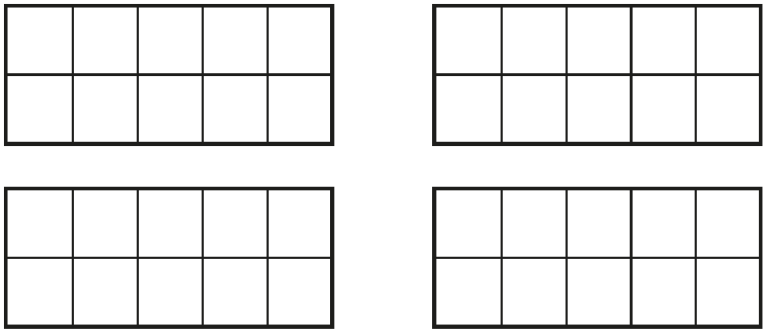

2

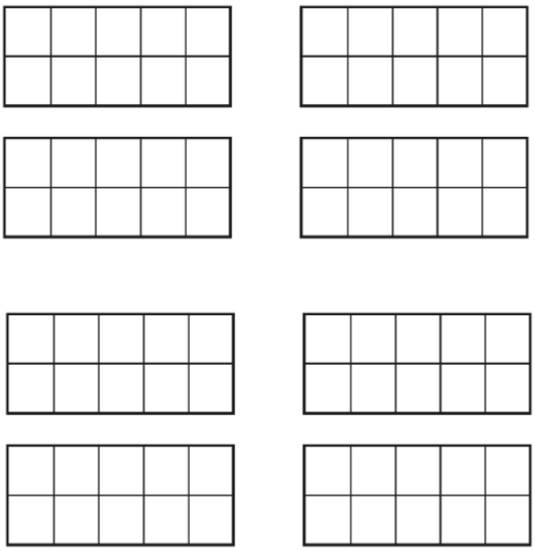

Complete the additions.

Use ten frames to help you.

a) 8 + 3 = 10 + ☐

b) 9 + 7 = 10 + ☐

3 Use number bonds to complete the additions.

The first one has been done for you.

a)

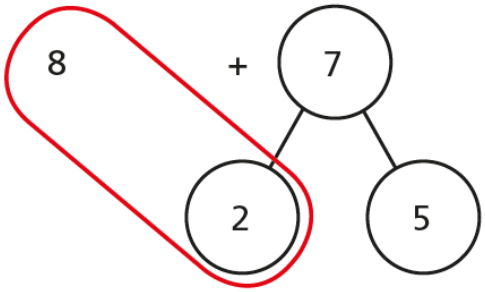

10 + 5 = 15

Deeper Learners

b)

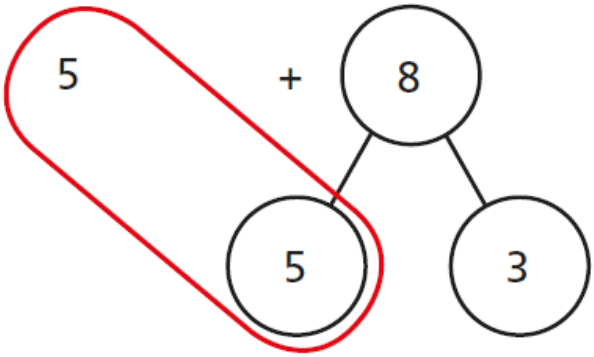

10 + 3 = ☐

c)

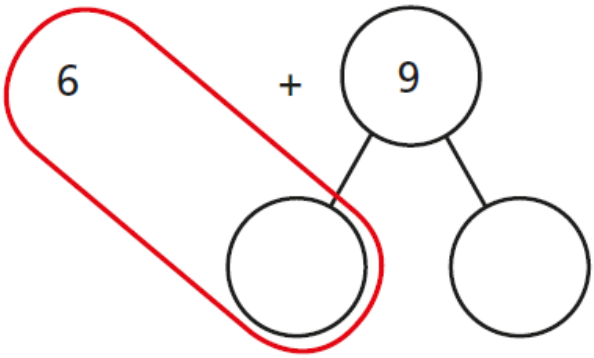

☐ + ☐ = ☐