Wednesday 27th January 2021 https://whiterosemaths.com/homelearning/year-1/week-11-number-place-value-within-20/

Tens and ones (1)

1

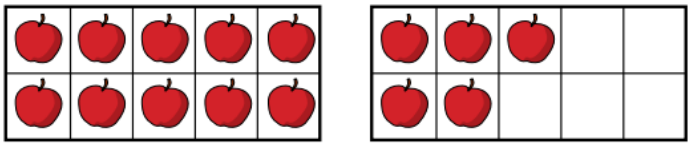

a) How many apples are there?

There is ☐ ten and ☐ ones.

There are ☐ apples.

b)

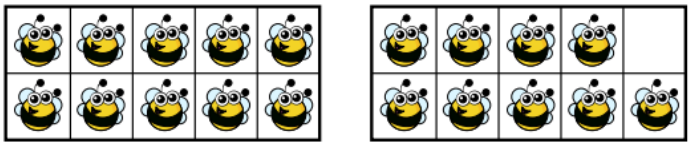

How many bees are there?

There is ☐ ten and ☐ ones.

There are ☐ bees.

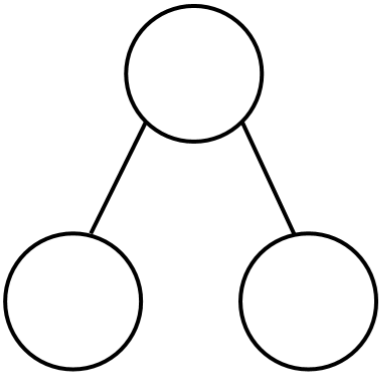

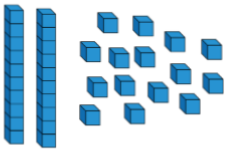

Deeper Learners

How many ways can you complete the part-whole model to show numbers up to 20, using the Base 10 equipment – you do not have to use it all.