Block diagrams

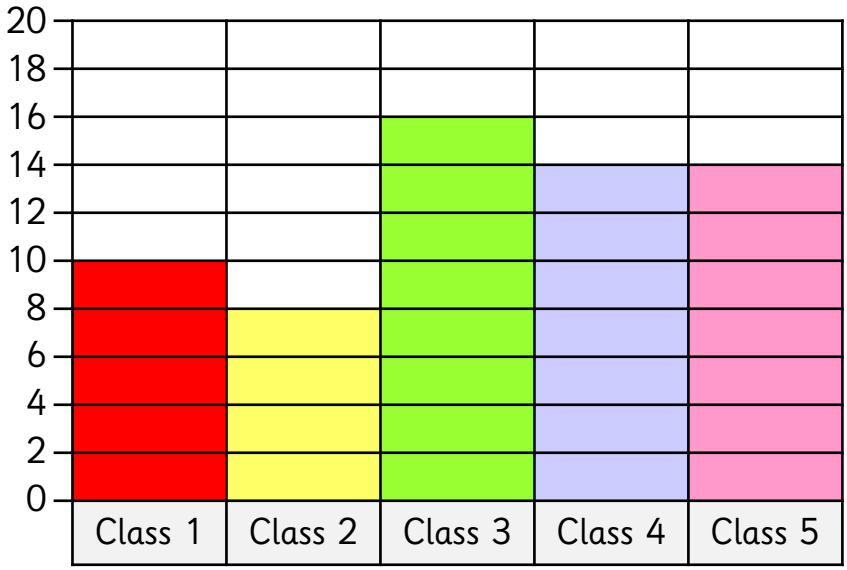

1 Sports Day results are shown on the block diagram below.

a) Which class collected the **most** points? _____

b) Which class collected 2 **more** points than Class 2? _____

c) Which class collected 8 **fewer** points than Class 3? _____

d) Which class collected the **fewest** points? _____

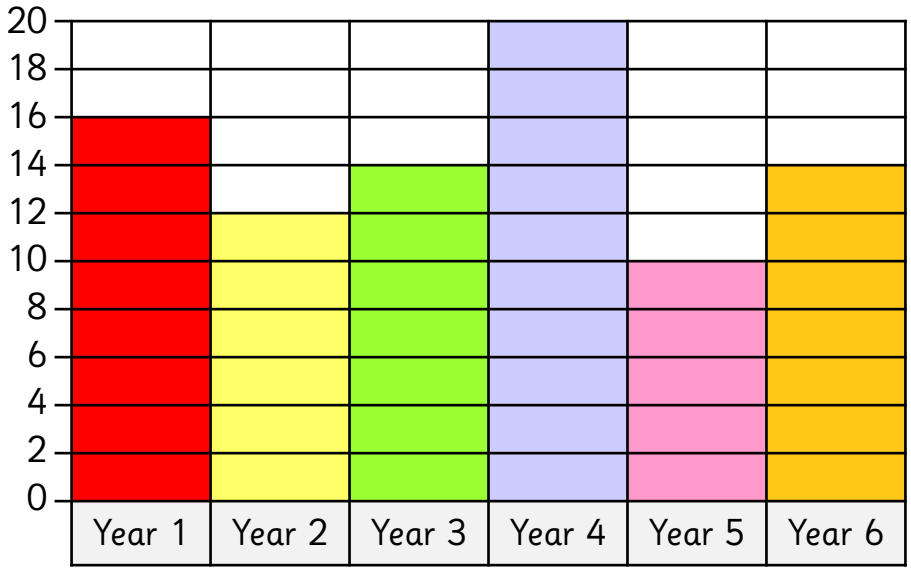

2 House points for each year group are shown on the diagram below.

a) Which year group collected the **most** house points? _____

b) Which year group collected 10 **more** house points than Year 5? _____

c) Which year group collected 4 **fewer** house points than Year 4? _____

d) Which year group collected the **fewest** house points? _____

© Primary Stars Education

Block diagrams

Use the tables to complete the block diagrams.

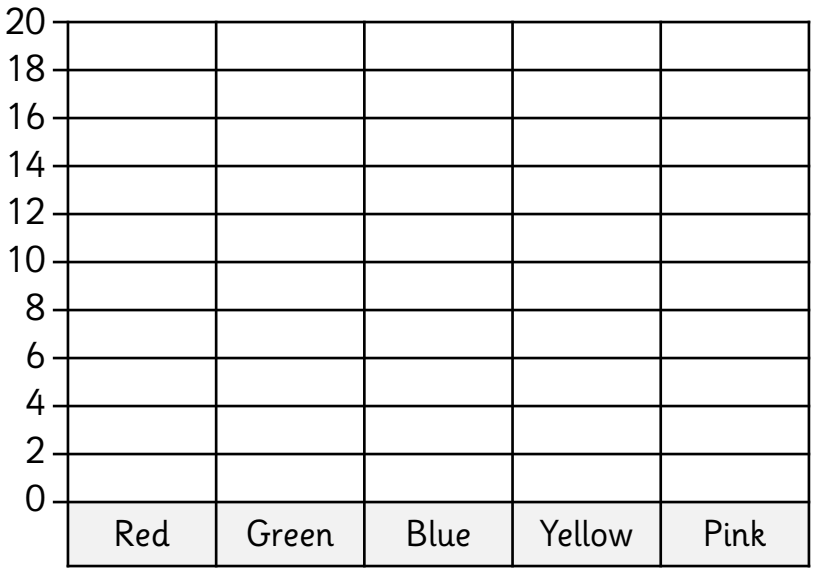

1 Children's favourite colour.

Colour	Number
Red	12
Green	8
Blue	14
Yellow	6
Pink	10

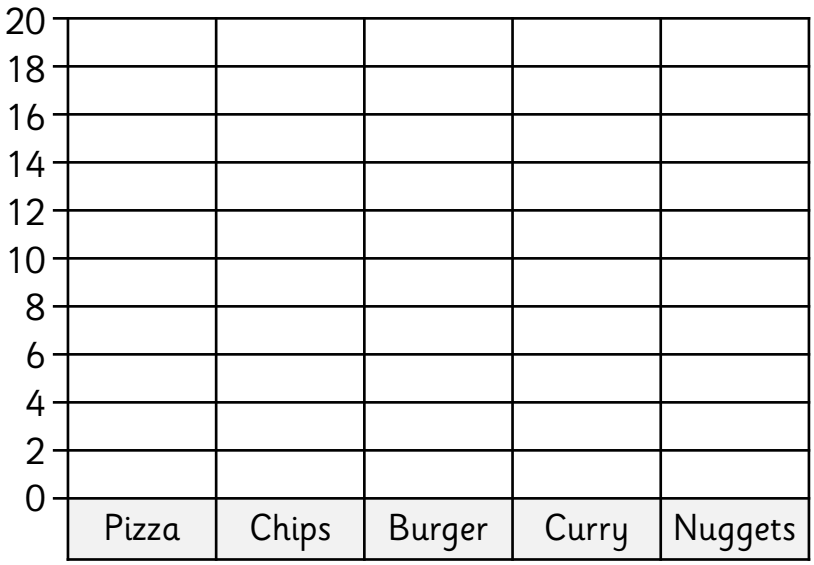

2 Children's favourite food.

Food	Number
Pizza	18
Chips	16
Burger	12
Curry	8
Nuggets	20

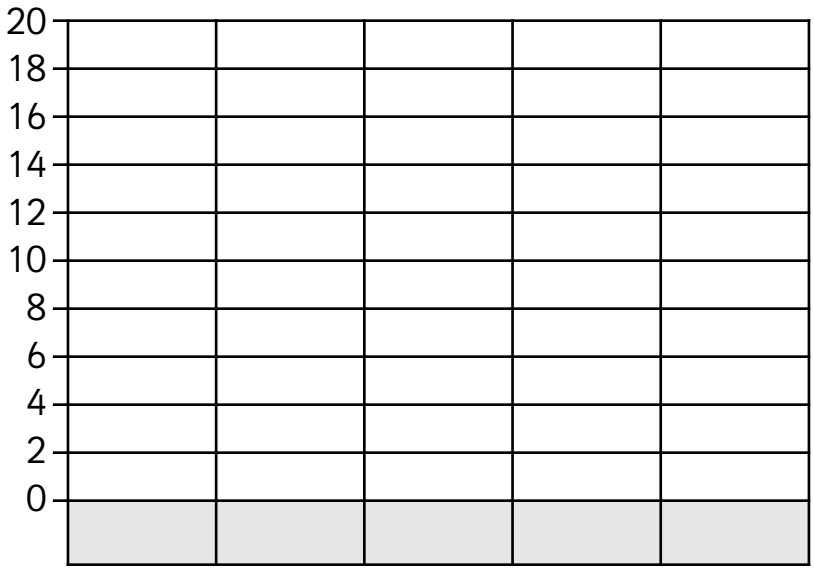

3 Number of pets owned.

Animal	Number
Dog	14
Cat	16
Rabbit	8
Budgie	8
Fish	4

© Primary Stars Education

Block diagrams

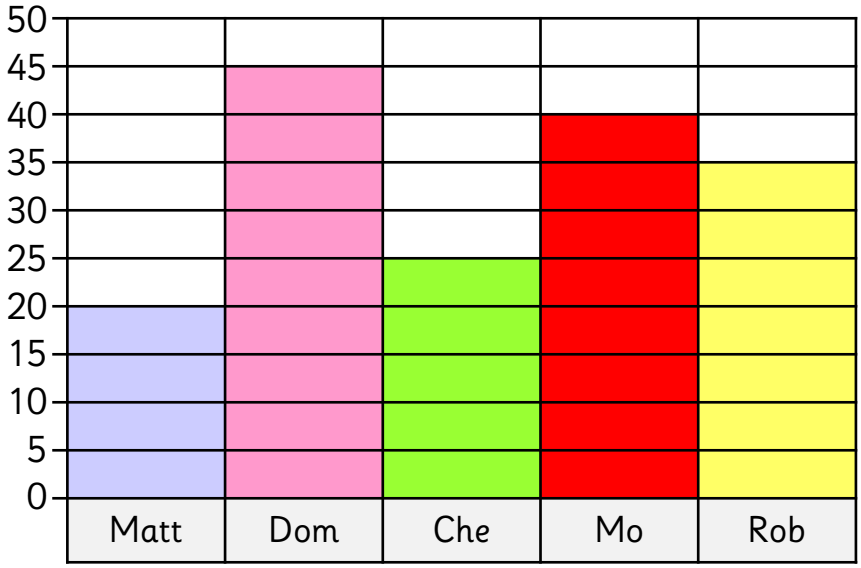

1 The results of a swimming competition are shown on the block diagram below.

a) How many more points did Rob score than Che? _____

b) Who collected 5 **more** points than Rob? _____

c) Who collected 20 **fewer** points than Dom? _____

d) What is the difference between highest and lowest scores? _____

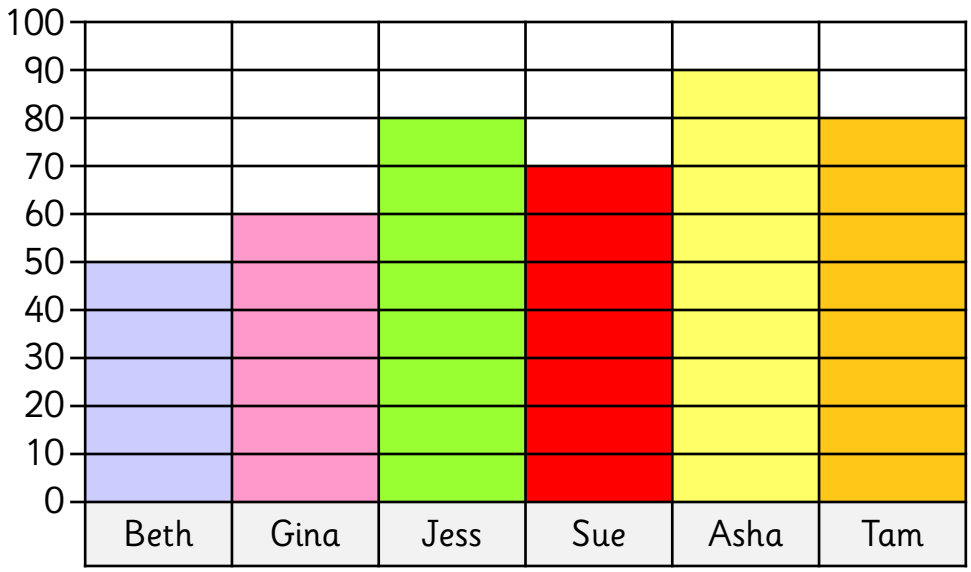

2 The results of Sports Day are shown on the block diagram below.

a) How many more point did Tam score than Gina? _____

b) Who collected 10 **more** points than Beth? _____

c) Who collected 10 **fewer** points than Jess? _____

d) What is the difference between highest and lowest scores? _____

© Primary Stars Education

Block diagrams

Use the tables to complete the block diagrams.

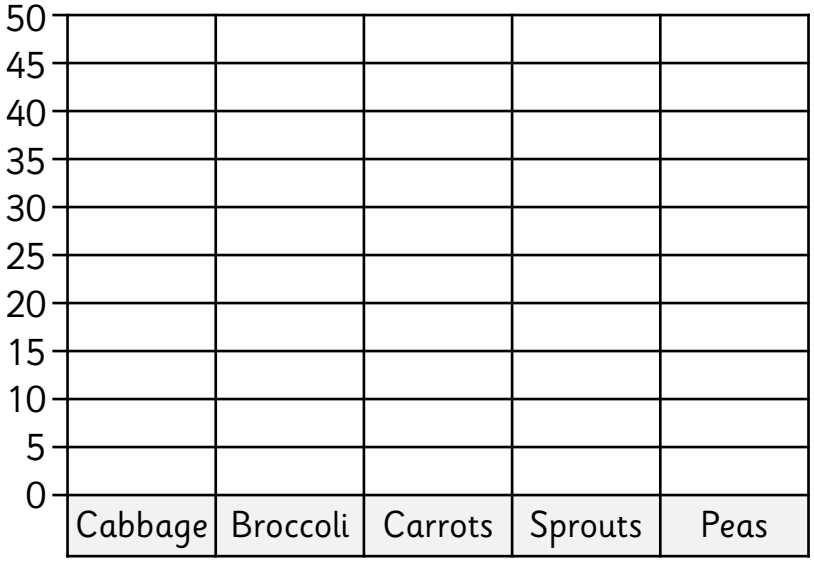

1 Children's favourite vegetable.

Vegetable	Number
Cabbage	25
Broccoli	20
Carrots	45
Sprouts	10
Peas	30

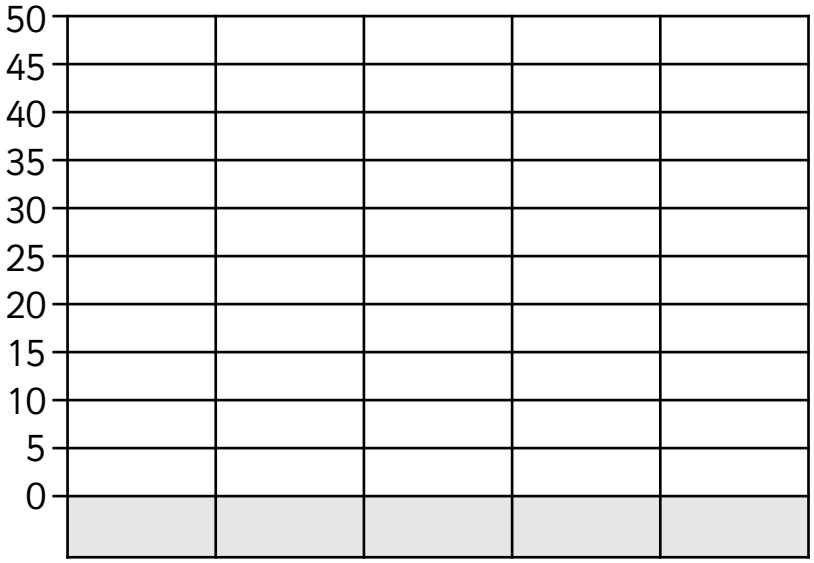

2 Children's favourite sport.

Sport	Number
Football	45
Netball	20
Hockey	35
Rugby	20
Tennis	50

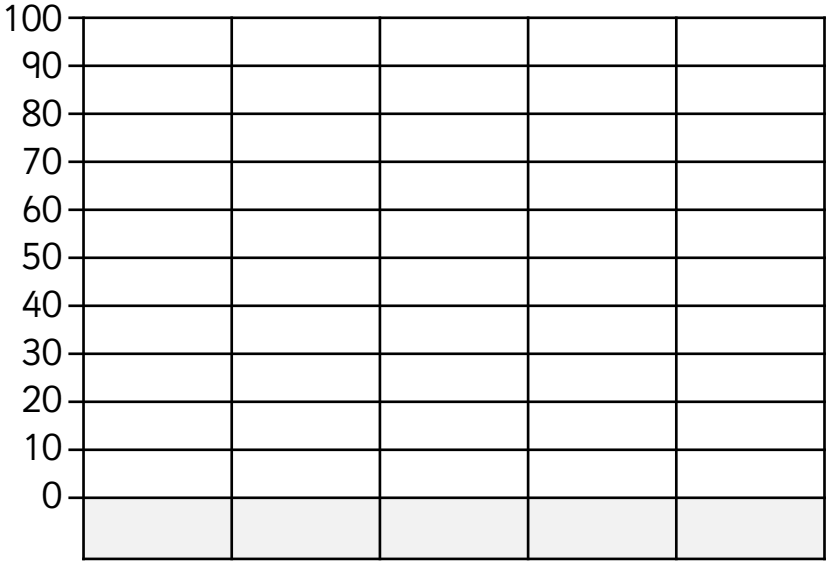

3 Children's favourite instrument.

Instrument	Number
Piano	60
Guitar	90
Violin	10
Flute	20
Drums	70

© Primary Stars Education

Block diagrams

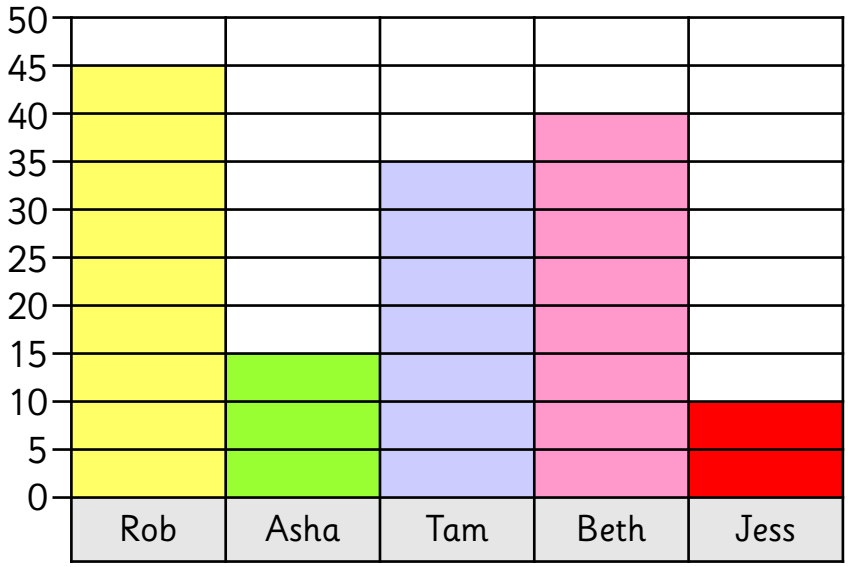

1 The results of a cycling race are shown on the block diagram below.

a) How many more points did Rob score than Asha? _____

b) Who collected 20 **more** points than Asha? _____

c) Who collected 25 **fewer** points than Beth? _____

d) What is the difference between highest and lowest scores? _____

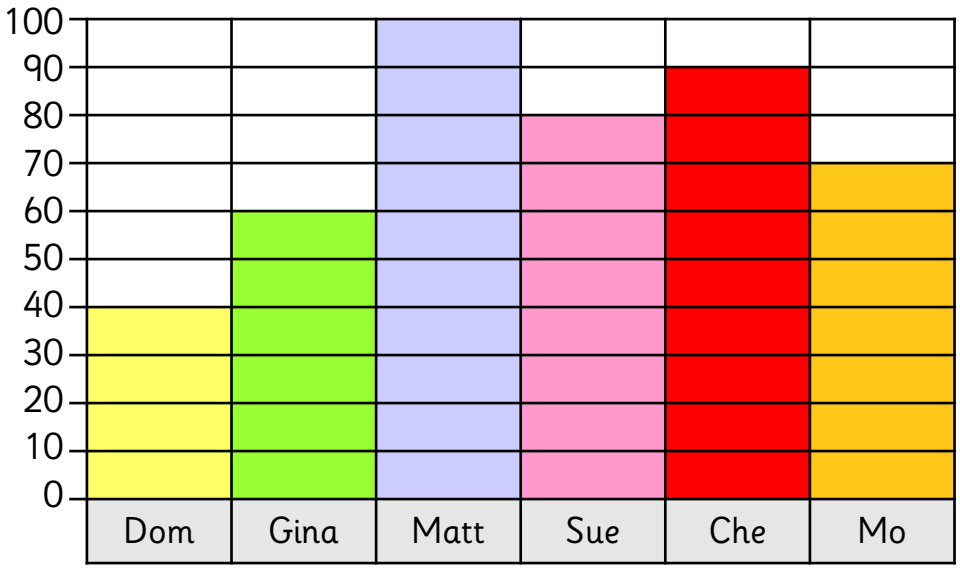

2 The results of a charity fun run are shown on the diagram below.

a) Who collected the **most** points? _____

b) Who collected 20 **more** points than Gina? _____

c) What is the difference between highest and lowest scores? _____

d) Which children had a combined score of 120? _____

© Primary Stars Education

Block diagrams

Create your own block diagrams to show the results in the table.

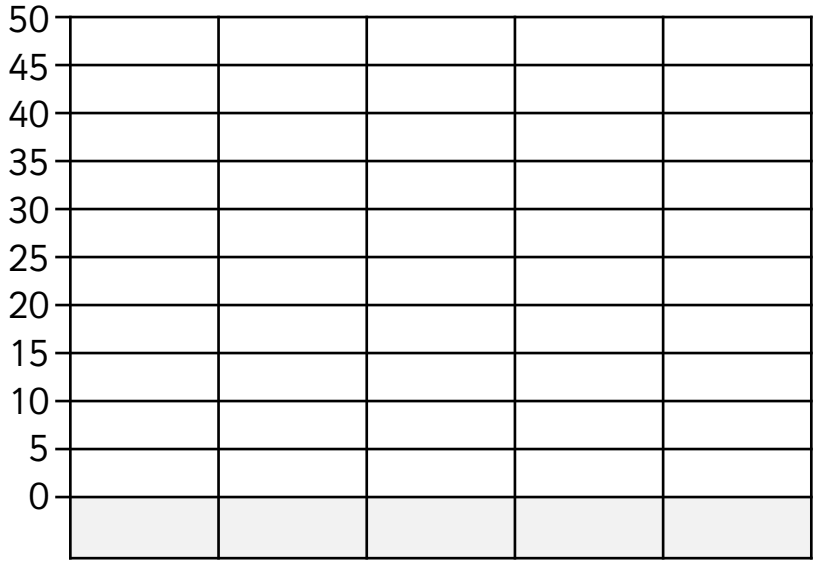

1 Children's favourite farm animals.

Farm animal	Number
Pig	25
Chicken	20
Cow	45
Goat	15
Horse	50

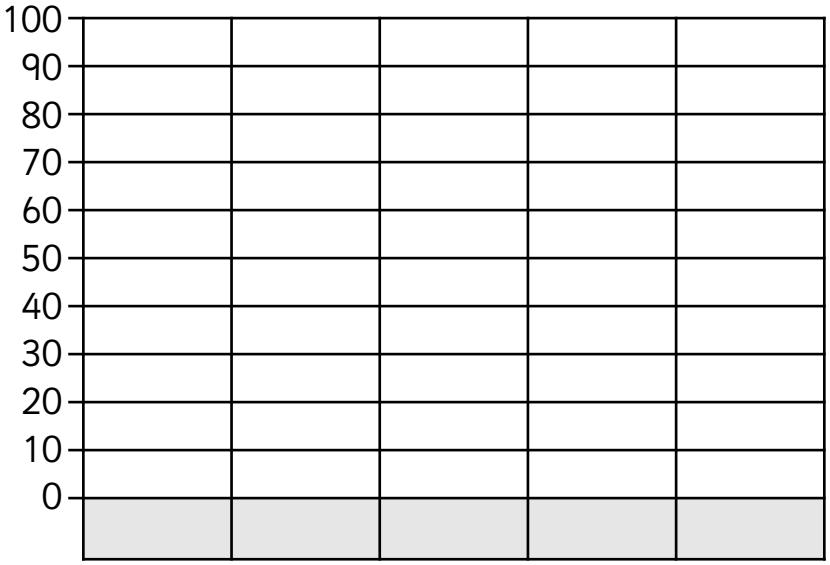

2 Favourite holiday destination.

Destination	Number
UK	50
France	60
Spain	80
Greece	40
Turkey	60

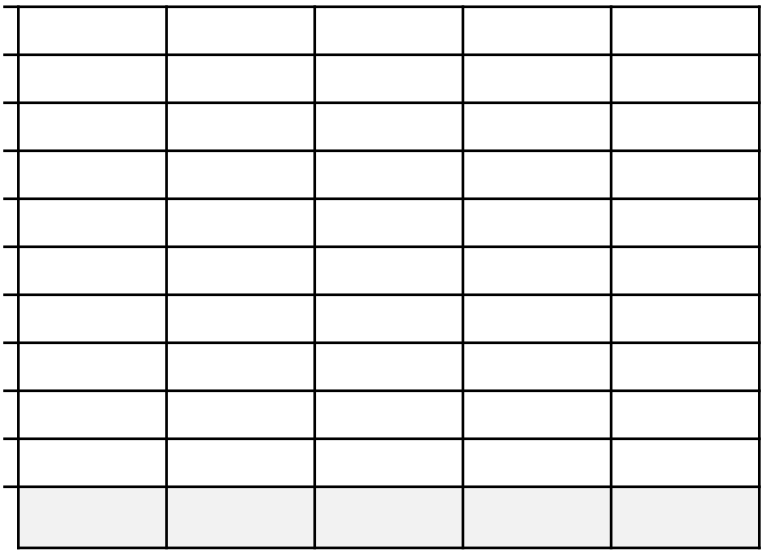

3 Children's favourite subject.

Subject	Number
Art	70
P.E.	90
Literacy	40
Science	30
Maths	20

© Primary Stars Education

Challenge Cards – Block diagrams

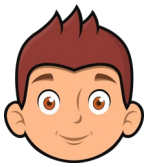

If you add green and yellow together, the total will equal red.

True or false?
Explain how you know.

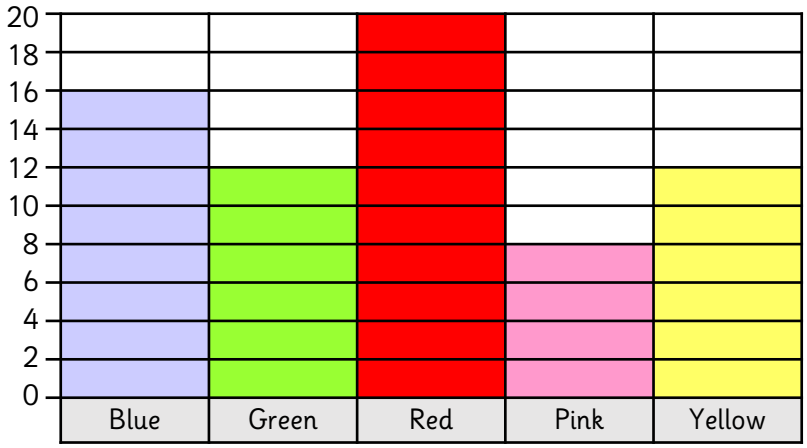

Give this block diagram a suitable title.

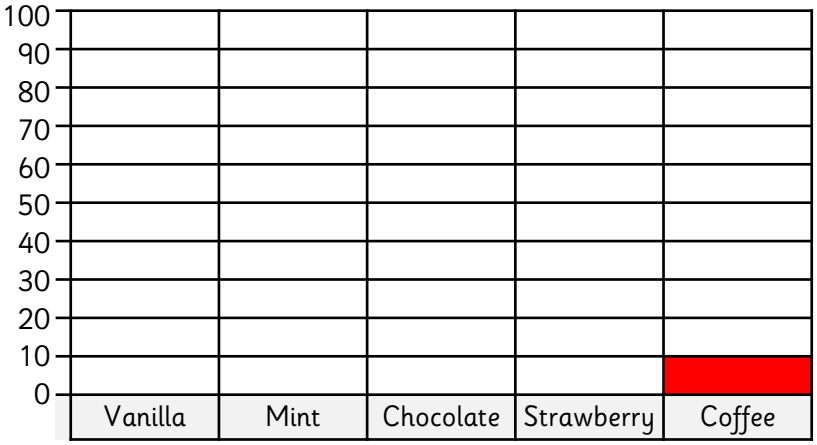

Use the clues to complete the block diagram.

- 30 more people chose mint than coffee.
- 20 fewer people bought strawberry compared to mint.
- Chocolate sold the most with 90, whilst vanilla sold 20 less.

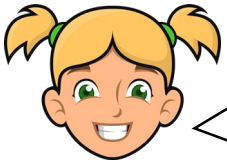

Daisies, buttercups and tulips have a combined total of 80.

Is Kat correct?
Explain how you know.

Create your own questions for a friend.

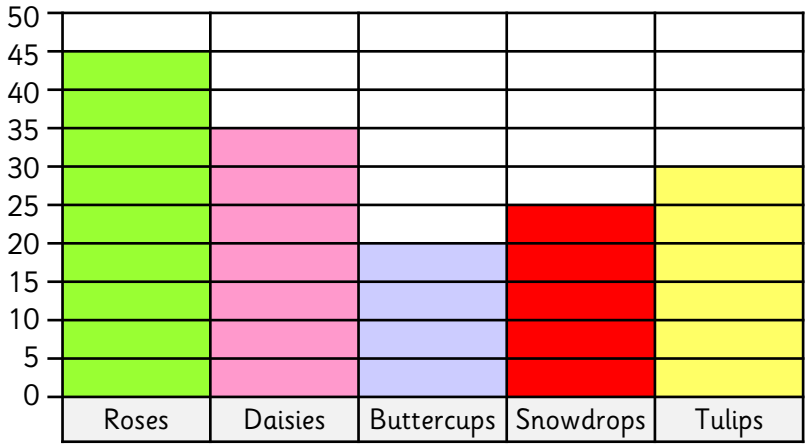

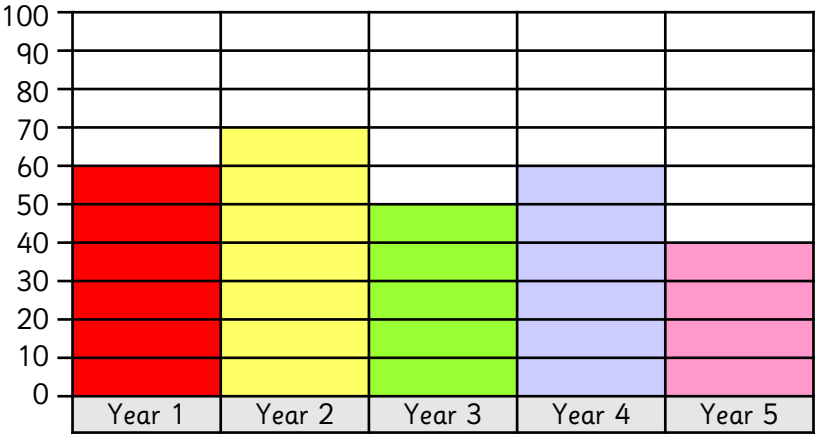

Spot the mistake. Explain your answer.

Class	Number of children
Year 1	60
Year 2	80
Year 3	50
Year 4	60
Year 5	40

© Primary Stars Education